Lösungswege 8 – Online

Arbeitsblatt

Thema: Stammfunktionen - Maturaformat		**Grundkompetenz: AN-R 3.2**
Name:	**Schwierigkeitsgrad:** mittel	**Klasse:**

Ordne jedem Graphen der Funktion f der linken Spalte einen passenden Graphen einer Stammfunktion F von f der rechten Spalte zu.

1	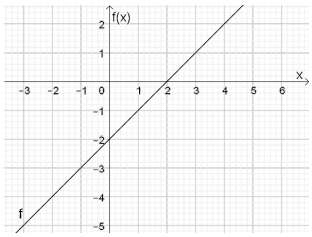	
2	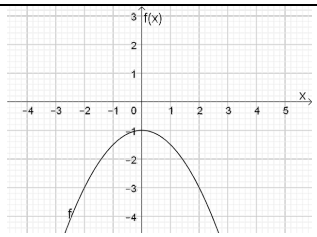	
3	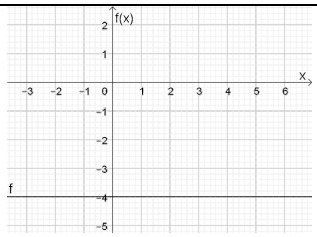	
4	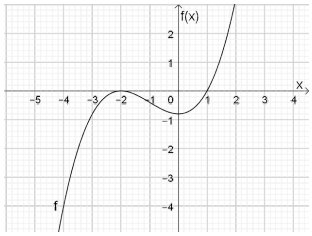	

A	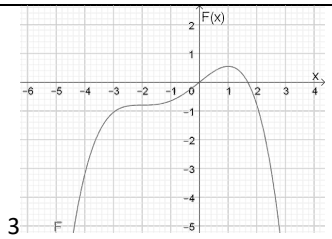	3
B	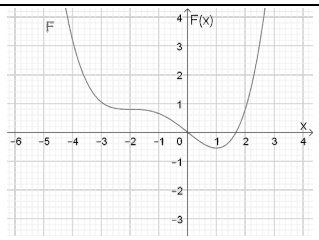	
C	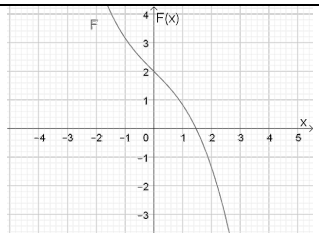	
D	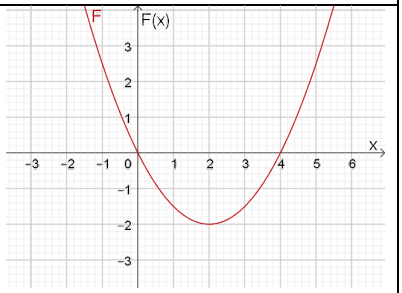	
E	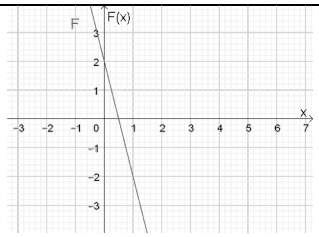	
F	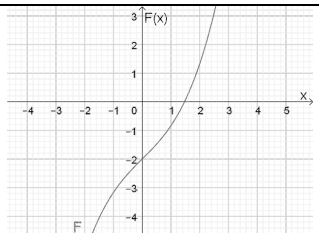	

© Österreichischer Bundesverlag Schulbuch GmbH & Co. KG, Wien 2025. | www.oebv.at | Lösungswege 8 SB | ISBN: 978-3-209-11496-9
Alle Rechte vorbehalten. Von dieser Druckvorlage ist die Vervielfältigung für den eigenen Unterrichtsgebrauch gestattet.
Die Kopiergebühren sind abgegolten. Für Veränderungen durch Dritte übernimmt der Verlag keine Verantwortung.

Lösungswege 8 – Online

Arbeitsblatt

Thema: Stammfunktionen - Maturaformat - Lösungen		**Grundkompetenz:** AN-R 3.2
Name:	**Schwierigkeitsgrad:** mittel	**Klasse:**

Ordne jedem Graphen der Funktion f der linken Spalte einen passenden Graphen einer Stammfunktion F von f der rechten Spalte zu

1	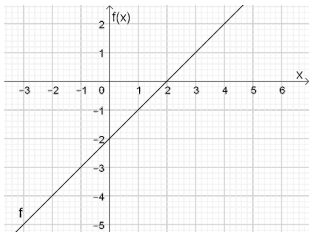	D
2	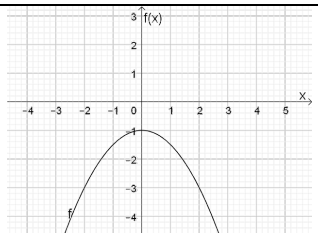	C
3	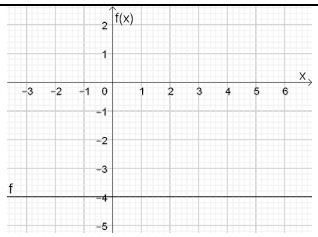	E
4	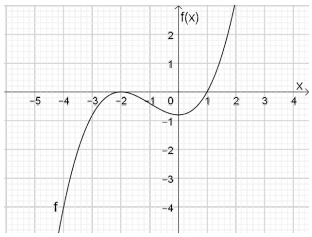	B

A	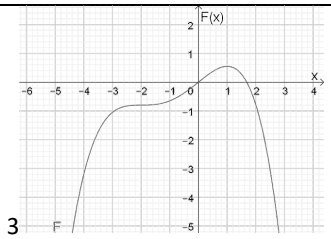
B	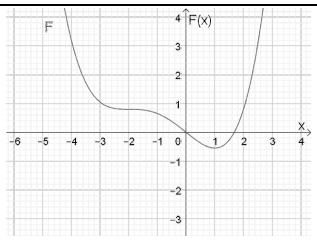
C	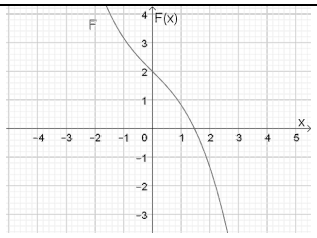
D	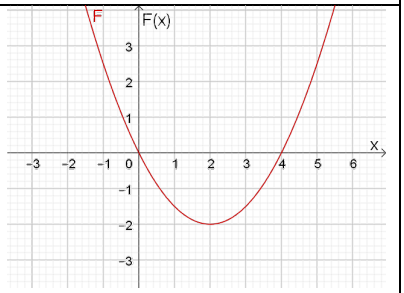
E	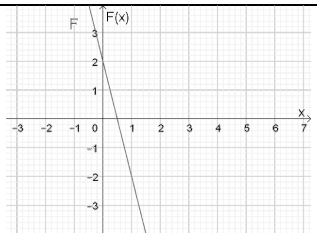
F	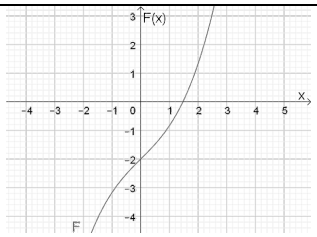

© Österreichischer Bundesverlag Schulbuch GmbH & Co. KG, Wien 2025. | www.oebv.at | Lösungswege 8 SB | ISBN: 978-3-209-11496-9
Alle Rechte vorbehalten. Von dieser Druckvorlage ist die Vervielfältigung für den eigenen Unterrichtsgebrauch gestattet.
Die Kopiergebühren sind abgegolten. Für Veränderungen durch Dritte übernimmt der Verlag keine Verantwortung.