1 Zeichne die Brüche am Zahlenstrahl ein.

$\frac{3}{8}$

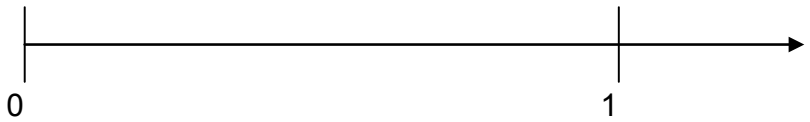

$\frac{7}{9}$

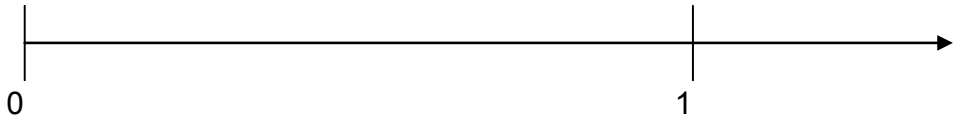

$\frac{9}{15}$

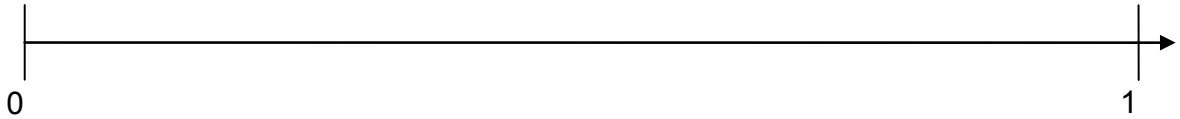

2 Wo liegt ein Ganzes?

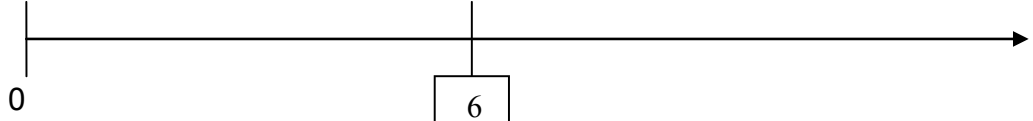

$\frac{6}{11}$

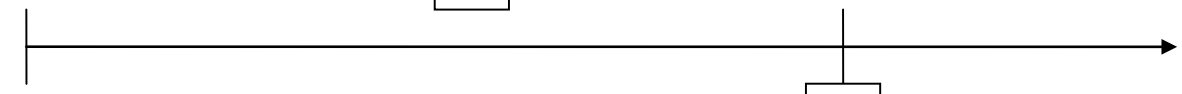

$\frac{11}{13}$

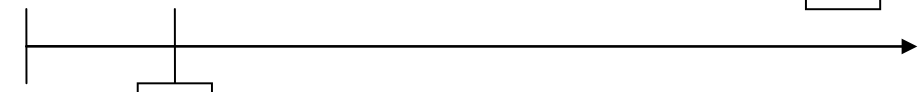

$\frac{4}{18}$

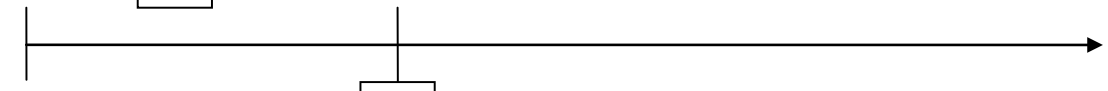

$\frac{5}{14}$

3

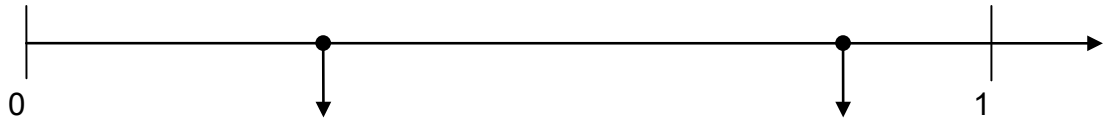

Welche Brüche sind markiert?

© Österreichischer Bundesverlag Schulbuch GmbH & Co. KG, Wien 2017 | www.oebv.at | Schritt für Schritt Mathematik 1
Alle Rechte vorbehalten. Von dieser Druckvorlage ist die Vervielfältigung für den eigenen Unterrichtsgebrauch gestattet.
Die Kopiergebühren sind abgegolten. Für Veränderungen durch Dritte übernimmt der Verlag keine Verantwortung.